Visit - www.exammix.com & Download : All Shift CBT Question Papers (Hindi & English)

PUNJAB POLICE

Police to its last particle is duty

Exam Name	INTELLIGENCE ASSITANT IN INTELLIGENCE CADRE OF PUNJAB POLICE AND CONSTABLE IN INVESTIGATION CADRE OF PUNJAB POLICE (PBI)- 2021
Registration Number	
Application No	
Roll No	
Name of Candidate	
Exam Date	07/09/2021
Shift	9:00 AM - 12:00 PM
Subject	Intelligence Assistant In Intelligence Cadre And Constable In Investigation Cadre

www.exammix.com

Section : **Intelligence Assistant In Intelligence Cadre And Constable In Investigation Cadre**

Q.1 International Children's Peace Prize 2020 has been given to _____.

Ans
✗ 1. Divina Maloum
✗ 2. Kehkashan Basu
✓ 3. Sadat Rahman
✗ 4. Greta Thunberg

Question ID : **63068046546**
Status : **Answered**
Chosen Option : **4**

Q.2 Which Constitutional Amendment of India provides that Delhi be called 'National Capital Territory of Delhi'?

ns
✗ 1. 65th Amendment
✗ 2. 70th Amendment
✗ 3. 72nd Amendment
✓ 4. 69th Amendment

Question ID : **63068046077**
Status : **nswered**
Chosen Option :

Downloaded from - www.exammix.com

Visit - www.exammix.com & Download : All Shift CBT Question Papers (Hindi & English)

Q.3 ਹੇਠਾਂ ਦਿੱਤਿਆਂ ਵਿੱਚੋਂ ਕਿਹੜਾ ਕਥਨ ਭਾਰਤ ਦੇ ਜੱਜ ਬਾਰੇ ਗਲਤ ਹੈ?

Ans

✔ 1.
8 ਸਾਲ ਦੇ ਅਨੁਭਵ ਵਾਲੇ ਐਡਵੋਕੇਟ ਨੂੰ ਸੁਪਰੀਮ ਕੋਰਟ ਵਿੱਚ ਜੱਜ ਦੇ ਤੌਰ 'ਤੇ ਨਿਯੁਕਤ ਕੀਤਾ ਜਾ ਸਕਦਾ ਹੈ।

✘ 2.
ਸੁਪਰੀਮ ਕੋਰਟ ਦੇ ਜੱਜ 65 ਸਾਲ ਦੀ ਉਮਰ ਹੋਣ 'ਤੇ ਸੇਵਾ-ਮੁਕਤ ਹੁੰਦੇ ਹਨ।

✘ 3.
ਸੰਵਿਧਾਨ ਕਈ ਤਰੀਕਿਆਂ ਨਾਲ ਸੁਪਰੀਮ ਕੋਰਟ ਦੇ ਜੱਜਾਂ ਦੀ ਸੁਤੰਤਰਤਾ ਸੁਨਿਸ਼ਚਿਤ ਕਰਦਾ ਹੈ।

✘ 4.
ਭਾਰਤ ਦੇ ਸੁਪਰੀਮ ਕੋਰਟ ਵਿੱਚ 30 ਜੱਜ ਅਤੇ ਇੱਕ ਚੀਫ਼ ਜਸਟਿਸ ਹੁੰਦਾ ਹੈ।

Question ID : **63068046104**
Status : **Answered**
Chosen Option : **4**

Q.4 **The 11th edition of Rashtriya Sanskriti Mahotsav was inaugurated in _____.**

Ans

✔ 1. West Bengal

✘ 2. Assam

✘ 3. Jharkhand

✘ 4. Karnataka

Question ID : **63068046458**
Status : **Answered**
Chosen Option : **4**

Q.5 **Who approvers the budgets of the Block Samiti and Distributes funds among them?**

Ans

✔ 1. Zilla Parishad

✘ 2. Gram Panchayat

✘ 3. Panchayat Simti

✘ 4. Municipal Corporation

Question ID : **63068046830**
Status : **Answered**
Chosen Option : **1**

Q.6 **With which of the following banks did United Bank of India merge in June 2020?**

Ans

✘ 1. State Bank of India

✘ 2. Central Bank of India

✘ 3. Canara Bank

✔ 4. Punjab National Bank

Question ID : **63068021778**
Status : **Answered**
Chosen Option : **4**

Downloaded from - www.exammix.com

Visit - www.exammix.com & Download : All Shift CBT Question Papers (Hindi & English)

Q.7 **Under which Article's jurisdiction does the Supreme Court have the power to settle the disputes related to the election of the President?**

Ans
- ✗ 1. Article 74
- ✓ 2. Article 71
- ✗ 3. Article 69
- ✗ 4. Article 52

Question ID : **63068046836**
Status : **Answered**
Chosen Option : **1**

Q.8 **What is the reason of malaria?**

Ans
- ✗ 1. Bite of female mosquito vectors
- ✓ 2. Bite of female Anopheles mosquito
- ✗ 3. Bite of male Anopheles mosquito
- ✗ 4. Bite of any mosquito

Question ID : **63068046589**
Status : **Answered**
Chosen Option : **2**

Q.9 **Who built the Akal Takht in Punjab?**

Ans
- ✗ 1. Guru Gobind Singh
- ✗ 2. Guru Har Rai
- ✓ 3. Guru Hargobind
- ✗ 4. Guru Ram Das

Question ID : **63068046721**
Status : **Answered**
Chosen Option : **3**

Q.10 **Which computer language is best for machine learning?**

Ans
- ✗ 1. JAVA
- ✗ 2. C
- ✓ 3. Python
- ✗ 4. C++

Question ID : **63068046627**
Status : **Answered**
Chosen Option : **1**

Q.11 **Which committee suggested the Panchayati Raj Finance Corporation to be set up?**

Ans
- ✗ 1. Balwant Rai Metha Committee
- ✗ 2. Ashok Mehta Committee
- ✓ 3. K Santhanam Committee
- ✗ 4. LM Singhvi Committee

Question ID : **63068046833**
Status : **Answered**
Chosen Option : **1**

www.exammix.com

Downloaded from - www.exammix.com

Visit - www.exammix.com & Download : All Shift CBT Question Papers (Hindi & English)

Q.12 Which of the following is not an application software?

Ans
✗ 1. Adobe photoshop
✗ 2. Corel Draw
✗ 3. MS word
✓ 4. Windows

Question ID : **63068046613**
Status : **Answered**
Chosen Option : **4**

Q.13

Ans
✓ 1.
✗ 2.
✗ 3.
✗ 4.

Question ID : **63068046562**
Status : **Answered**
Chosen Option : **3**

Q.14 The Constituent Assembly was set according to the proposals of:

Ans
✗ 1. the Rajagopalachari Plan
✗ 2. the Cripps Mission
✗ 3. the Mountbatten Plan
✓ 4. the Cabinet Mission

Question ID : **63068044091**
Status : **Answered**
Chosen Option : **2**

Q.15 In May 2020, Rajiv Gandhi Kisan Nyay scheme was launched by _____.

Ans
✗ 1. Uttar Pradesh
✗ 2. Odisha
✗ 3. Andhra Pradesh
✓ 4. Chhattisgarh

Question ID : **63068046509**
Status : **Answered**
Chosen Option : **4**

Q.16 What was introduced in green revolution in Punjab?

Ans
✗ 1. Surface irrigation
✗ 2. Solar energy
✗ 3. Watershed Management
✓ 4. HYV seeds

Question ID : **63068046749**
Status : **Answered**
Chosen Option : **4**

www.exammix.com

Downloaded from - www.exammix.com

Visit - www.exammix.com & Download : All Shift CBT Question Papers (Hindi & English)

Q.17 What is not a component of GSM network?

Ans
✗ 1. Network Switching Subsystem
✓ 2. Packet Control Function
✗ 3. Mobile Station
✗ 4. Base Station Subsystem

Question ID : **63068046564**
Status : **Answered**
Chosen Option : **2**

Q.18 Which state hosted the Mandu Festival 2021?

Ans
✗ 1. Bihar
✗ 2. Gujarat
✓ 3. Madhya Pradesh
✗ 4. Odisha

Question ID : **63068046443**
Status : **Answered**
Chosen Option : **4**

Q.19

Ans
✗ 1.
✓ 2.
✗ 3.
✗ 4.

Question ID : **63068046671**
Status : **Answered**
Chosen Option : **3**

Q.20 Khelo India University Games 2021 will be hosted by _____.

Ans
✗ 1. Maharashtra
✗ 2. Odisha
✗ 3. Manipur
✓ 4. Karnataka

Question ID : **63068046468**
Status : **Answered**
Chosen Option : **4**

www.exammix.com

Downloaded from - www.exammix.com

Visit - www.exammix.com & Download : All Shift CBT Question Papers (Hindi & English)

Q.21

Ans
✔ 1.
✘ 2.
✘ 3.
✘ 4.

Question ID : **63068039422**
Status : **Answered**
Chosen Option : **4**

Q.22 Panna Tiger Reserve got UNESCO's biosphere reserve status in November 2020. It is located in _____.

Ans
✘ 1. Assam
✘ 2. Kerala
✔ 3. Madhya Pradesh
✘ 4. Karnataka

Question ID : **63068046503**
Status : **Answered**
Chosen Option : **2**

Q.23

Ans
✘ 1.
✔ 2.
✘ 3.
✘ 4.

Question ID : **63068046710**
Status : **Answered**
Chosen Option : **2**

Q.24 What will you use if you want to compress a large file into small file?

Ans
✘ 1. Windows
✘ 2. Winmacro
✘ 3. Wincompressor
✔ 4. Winzip

Question ID : **63068046625**
Status : **Answered**
Chosen Option : **4**

www.exammix.com

Downloaded from - www.exammix.com

Visit - www.exammix.com & Download : All Shift CBT Question Papers (Hindi & English)

Q.25 **Which of the following Indian cities is mainly known for high-quality marble mines and production?**

Ans
- ✗ 1. Pune
- ✗ 2. Agra
- ✓ 3. Katni
- ✗ 4. Bhubaneshwar

Question ID : **63068021719**
Status : **Answered**
Chosen Option : **3**

Q.26

Ans
- ✗ 1.
- ✓ 2.
- ✗ 3.
- ✗ 4.

Question ID : **63068021673**
Status : **Answered**
Chosen Option : **2**

Q.27 **What is the length of a train which crosses a bridge of 100 m in 15 sec with a speed of 30 km/h?**

Ans
- ✗ 1. 20.15 m
- ✓ 2. 62 m
- ✗ 3. 23.15 m
- ✗ 4. 19.06 m

Question ID : **63068046630**
Status : **Answered**
Chosen Option : **4**

Q.28 **What is the state bird of Punjab?**

Ans
- ✗ 1. Indian Peafowl
- ✗ 2. Rain Quail
- ✓ 3. Northern Goshawk
- ✗ 4. Lesser Whistling Duck

Question ID : **63068046764**
Status : **Answered**
Chosen Option : **3**

www.exammix.com

Downloaded from - www.exammix.com

Visit - www.exammix.com & Download : All Shift CBT Question Papers (Hindi & English)

Q.29

Ans
✗ 1.
✗ 2.
✓ 3.
✗ 4.

Question ID : **63068044106**
Status : **Answered**
Chosen Option : **3**

Q.30 Which of the following states is the highest producer of Jute fibre?

Ans
✓ 1. West Bengal
✗ 2. Bihar
✗ 3. Andhra Pradesh
✗ 4. Assam

Question ID : **63068021721**
Status : **Answered**
Chosen Option : **2**

Q.31 While experimenting which particles are used to fall on the thin gold foil in Rutherford's model of an atom?

Ans
✓ 1. Alpha particle
✗ 2. Gama particle
✗ 3. Beta particle
✗ 4. Delta particle

Question ID : **63068046629**
Status : **Answered**
Chosen Option : **4**

Q.32 Which country is set to build world's first platypus sanctuary?

Ans
✓ 1. Australia
✗ 2. Denmark
✗ 3. Russia
✗ 4. India

Question ID : **63068046560**
Status : **Answered**
Chosen Option : **4**

www.exammix.com

Downloaded from - www.exammix.com

Visit - www.exammix.com & Download : All Shift CBT Question Papers (Hindi & English)

Q.33 _____ coal, aka brown coal, is the lowest grade coal with the least concentration of carbon.

Ans
✗ 1. Bituminous coal
✓ 2. Lignite
✗ 3. Peat
✗ 4. Anthracite

Question ID : **63068046637**
Status : **Answered**
Chosen Option : **1**

Q.34 'Net-Zero Banking Alliance' is convened by which of the following organisations?
I. UN Environment Programme
II. International Monetary Fund
III. World Trade Organisation

Ans
✗ 1. II and III
✗ 2. I and II
✓ 3. Only I
✗ 4. I and III

Question ID : **63068046544**
Status : **Answered**
Chosen Option : **2**

Q.35 Which insurance company has launched a customer service chatbot named 'LiGo' on the Google Assistant platform?

Ans
✓ 1. ICICI Prudential Life Insurance
✗ 2. Bharati AXA Life Insurance
✗ 3. SBI Life Insurance
✗ 4. Birla Sun Life Insurance

Question ID : **63068046525**
Status : **Answered**
Chosen Option : **3**

Q.36 Which of the following statements is correct regarding the International Kite Festival 2021?
I. It was celebrated in Gujarat.
II. It was celebrated for four days.

Ans
✗ 1. Neither I nor II
✗ 2. Both I and II
✗ 3. Only II
✓ 4. Only I

Question ID : **63068046464**
Status : **Answered**
Chosen Option : **2**

www.exammix.com

Downloaded from - www.exammix.com

Visit - www.exammix.com & Download : All Shift CBT Question Papers (Hindi & English)

Q.37 The present Attorney General of India (as of August 2021) is _____.

Ans
1. Tushar Mehta
2. Mukul Rohtagi
3. KK Venugopal
4. Harish Salve

Question ID : **63068046807**
Status : **Answered**
Chosen Option : **3**

Q.38 Frequency bands for mobile to base station is in range of ____.

Ans
1. 54-172 MHz
2. 896-901 MHz
3. 96-101 MHz
4. 88-108 MHz

Question ID : **63068046576**
Status : **Answered**
Chosen Option : **2**

Q.39 Who appoints the Speaker of the Legislative Assembly?

Ans
1. President
2. Members of the assembly
3. Governor
4. Chief Minister

Question ID : **63068044121**
Status : **Answered**
Chosen Option : **1**

Q.40 The Article in the Indian Constitution that provides for dissolution of a State Assembly by the President is _____.

Ans
1. Article 355
2. Article 356
3. Article 270
4. Article 269

Question ID : **63068046794**
Status : **Answered**
Chosen Option : **2**

www.exammix.com

Downloaded from - www.exammix.com

Visit - www.exammix.com & Download : All Shift CBT Question Papers (Hindi & English)

Q.41

Ans
✔ 1.
✘ 2.
✘ 3.
✘ 4.

Question ID : **63068041288**
Status : **Answered**
Chosen Option : **1**

Q.42 Find the value of x, if the mean of 12, 14.5, 17.2, x, 18.9, 22.4, 25, 26.1, 27, 28.4 is 21

Ans
✔ 1. 18.5
✘ 2. 18.1
✘ 3. 18.2
✘ 4. 18.7

Question ID : **63068046976**
Status : **Answered**
Chosen Option : **3**

Q.43

Ans
✘ 1.
✘ 2.
✘ 3.
✔ 4.

Question ID : **63068040714**
Status : **Answered**
Chosen Option : **4**

www.exammix.com

Downloaded from - www.exammix.com

Visit - www.exammix.com & Download : All Shift CBT Question Papers (Hindi & English)

Q.44

Ans
✗ 1.
✗ 2.
✓ 3.
✗ 4.

Question ID : **63068040549**
Status : **Answered**
Chosen Option : **2**

Q.45

Ans
✗ 1.
✗ 2.
✓ 3.
✗ 4.

Question ID : **63068041341**
Status : **Answered**
Chosen Option : **2**

Q.46 A can do a piece of work in 3 days and B can do it in 6 days. How much time will both take to finish the work?

Ans
✗ 1. 3 days
✓ 2. 2 days
✗ 3. 4.5 days
✗ 4. 5 days

Question ID : **63068031307**
Status : **Answered**
Chosen Option : **2**

Q.47 Which of the following is the average of the first seven odd numbers?

Ans
✓ 1. 7
✗ 2. 4
✗ 3. 10
✗ 4. 6

Question ID : **63068046986**
Status : **Answered**
Chosen Option : **1**

www.exammix.com

Downloaded from - www.exammix.com

Visit - www.exammix.com & Download : All Shift CBT Question Papers (Hindi & English)

Q.48 **Find x**

Ans
✗ 1. 16
✗ 2. 8
✗ 3. 2
✓ 4. 4

Question ID : **63068042515**
Status : **Answered**
Chosen Option : **4**

Q.49 **Sum of two numbers a and b = 1050. What is the maximum value of the HCF between a and b, if, a and b are two distinct numbers?**

Ans
✗ 1.
✗ 2.
✓ 3.
✗ 4.

Question ID : **63068040389**
Status : **Answered**
Chosen Option : **4**

Q.50 **Find the average of the sum of cubes of the first five prime numbers.**

Ans
✗ 1. 145.7
✗ 2. 470.7
✗ 3. 302.5
✓ 4. 366.8

Question ID : **63068046987**
Status : **Answered**
Chosen Option : **3**

Q.51 **The four walls of Sham's cuboidal room are to be painted. There are three windows, each of dimensions 25 cm × 30 cm, and two doors, each of dimensions 90 cm × 200 cm. The dimensions of the ceiling are 6 m × 9 m and the ceiling is at a height of 10 m from the floor. Find the cost of painting Sham would incur if the rate of painting is Rs 40 per m^2.**

Ans
✗ 1. ₹ 12000
✓ 2. ₹ 11847
✗ 3. ₹ 11853
✗ 4. ₹ 11925

Question ID : **63068031369**
Status : **Answered**
Chosen Option : **4**

www.exammix.com

Downloaded from - www.exammix.com

Visit - www.exammix.com & Download : All Shift CBT Question Papers (Hindi & English)

Q.52

Ans
✔ 1.
✘ 2.
✘ 3.
✘ 4.

Question ID : **63068041163**
Status : **Answered**
Chosen Option : **1**

Q.53 The least number which must be added to 1124 so as to get a perfect square is:

Ans
✘ 1. 35
✘ 2. 27
✘ 3. 30
✔ 4. 32

Question ID : **63068026765**
Status : **Answered**
Chosen Option : **4**

Q.54 What is the largest 4-digit number that is EXACTLY divisible by 77?

Ans
✘ 1. 9956
✘ 2. 9977
✘ 3. 9964
✔ 4. 9933

Question ID : **63068026964**
Status : **Answered**
Chosen Option : **4**

Q.55

Ans
✔ 1.
✘ 2.
✘ 3.
✘ 4.

Question ID : **63068026925**
Status : **Answered**
Chosen Option : **1**

Q.56 If 5 workers collect 80 kg of cotton in 10 days, how many kg of cotton will 7 workers collect in 5 days?

Ans
✘ 1. 65 kg
✘ 2. 66 kg
✔ 3. 56 kg
✘ 4. 77 kg

Question ID : **63068046963**
Status : **Answered**
Chosen Option : **3**

www.exammix.com

Downloaded from - www.exammix.com

Visit - www.exammix.com & Download : All Shift CBT Question Papers (Hindi & English)

Q.57

Ans
✗ 1.
✓ 2.
✗ 3.
✗ 4.

Question ID : **63068040616**
Status : **Answered**
Chosen Option : **2**

Q.58

Ans
✗ 1.
✗ 2.
✗ 3.
✓ 4.

Question ID : **63068041500**
Status : **Answered**
Chosen Option : **4**

Q.59

Ans
✗ 1.
✓ 2.
✗ 3.
✗ 4.

Question ID : **63068041112**
Status : **Answered**
Chosen Option : **2**

www.exammix.com

Downloaded from - www.exammix.com

Visit - www.exammix.com & Download : All Shift CBT Question Papers (Hindi & English)

Q.60

Ans
✗ 1.
✗ 2.
✗ 3.
✓ 4.

Question ID : **63068026744**
Status : **Answered**
Chosen Option : **1**

Q.61

Ans
✗ 1.
✗ 2.
✓ 3.
✗ 4.

Question ID : **63068041302**
Status : **Answered**
Chosen Option : **3**

Q.62

Ans
✗ 1.
✗ 2.
✗ 3.
✓ 4.

Question ID : **63068040585**
Status : **Answered**
Chosen Option : **4**

www.exammix.com

Downloaded from - www.exammix.com

Visit - www.exammix.com & Download : All Shift CBT Question Papers (Hindi & English)

Q.63

Ans
✗ 1.
✗ 2.
✓ 3.
✗ 4.

Question ID : **63068042675**
Status : **Answered**
Chosen Option : **1**

Q.64

Ans
✓ 1.
✗ 2.
✗ 3.
✗ 4.

Question ID : **63068026731**
Status : **Answered**
Chosen Option : **2**

Q.65 The average weight of 10 boys in a class is 50 kg and that of the remaining 8 boys is 45 kg. Find the approximate average weight of all the boys in the class taken together.

Ans
✗ 1. 65.55 kg
✓ 2. 47.78 kg
✗ 3. 57.45 kg
✗ 4. 45.37 kg

Question ID : **63068046982**
Status : **Answered**
Chosen Option : **2**

Q.66 A bus meets with a collision after traveling 50 km. Later it travels at (3/4)th of the usual speed and reaches 45 minutes late. Had the collision happened 10 km further ahead, it would have reached 35 minutes late. Find the usual speed.

Ans
✗ 1. 50km/h
✗ 2. 25km/h
✓ 3. 20km/h
✗ 4. 30km/h

Question ID : **63068042628**
Status : **Answered**
Chosen Option : **2**

www.exammix.com

Downloaded from - www.exammix.com

Visit - www.exammix.com & Download : All Shift CBT Question Papers (Hindi & English)

Q.67

Ans
✗ 1.
✓ 2.
✗ 3.
✗ 4.

Question ID : **63068026950**
Status : **Answered**
Chosen Option : **2**

Q.68 The ratio of Mr. Tom's current age to Mr Jerry's current age is 8 : 5, and the product of their current ages is 1960. Calculate the ratio of their ages after 6 years.

Ans
✓ 1. 62:41
✗ 2. 2:3
✗ 3. 3:2
✗ 4. 41:62

Question ID : **63068042612**
Status : **Answered**
Chosen Option : **1**

Q.69 A mixture of milk and water in a bottle has a ratio of 4.3:1.7. What is the approximate percentage of milk in the bottle?

Ans
✗ 1. 33.33%
✗ 2. 75%
✗ 3. 67%
✓ 4. 71.67%

Question ID : **63068042602**
Status : **Answered**
Chosen Option : **4**

Q.70 Find the circumference (in cm^2) of the largest possible circle that can be drawn inside a rectangle of length 32 cm and breadth 12 cm. [Use π = 22/7 and choose the option that is closest to the correct answer.]

Ans
✗ 1. 192
✓ 2. 37.7
✗ 3. 112.32
✗ 4. 113.14

Question ID : **63068042676**
Status : **Answered**
Chosen Option : **2**

www.exammix.com

Downloaded from - www.exammix.com

Visit - www.exammix.com & Download : All Shift CBT Question Papers (Hindi & English)

Q.71

Ans
✗ 1.
✗ 2.
✓ 3.
✗ 4.

Question ID : **63068026041**
Status : **Answered**
Chosen Option : **2**

Q.72 In the question two statements are given, followed by two conclusions, I and II. You have to consider the statement to be true even if it seems to be at variance from commonly known facts. You have to decide which of the given conclusions, if any, follows from the given statement.
Statements:
1. Each true are false.
2. No false is right.
Conclusions:
I. No true is right.
II. Some false are true.

Ans
✗ 1. Neither conclusion I nor II follow.
✗ 2. Only conclusion I follows.
✓ 3. Both conclusion I and II follow.
✗ 4. Only conclusion II follows.

Question ID : **63068047004**
Status : **Answered**
Chosen Option : **3**

Q.73 Which number will come in place of the question mark (?) in the given number series?

78, 109, ?, 171, 202

Ans
✗ 1. 130
✗ 2. 125
✓ 3. 140
✗ 4. 145

Question ID : **63068026160**
Status : **Answered**
Chosen Option : **3**

Q.74 Select the number that can replace the question mark (?) in the following series.
15, 45, 135, 405, ?

Ans
✗ 1. 565
✓ 2. 1215
✗ 3. 945
✗ 4. 650

Question ID : **63068038901**
Status : **Answered**
Chosen Option : **2**

www.exammix.com

Downloaded from - www.exammix.com

Visit - www.exammix.com & Download : All Shift CBT Question Papers (Hindi & English)

Q.75 Study the following arrangement carefully and answer the question given below:
'A @ B' means "A is brother of B".
'A & B' means "A is father of B".
'A % B' means "A is daughter of B".
'A # B' means "A is sister of B".
How is F related to C in expression " C @ D % E # F & G"

Ans
✔ 1. Mother's brother
✘ 2. Father's brother
✘ 3. Father
✘ 4. Father's father

Question ID : **63068047066**
Status : **Answered**
Chosen Option : **1**

Q.76

Ans
✘ 1.
✘ 2.
✘ 3.
✔ 4.

Question ID : **63068038199**
Status : **Answered**
Chosen Option : **4**

Q.77

Ans
✘ 1.
✘ 2.
✘ 3.
✔ 4.

Question ID : **63068038962**
Status : **Answered**
Chosen Option : **2**

Q.78

Ans
✘ 1.
✔ 2.
✘ 3.
✘ 4.

Question ID : **63068038796**
Status : **Answered**
Chosen Option : **3**

www.exammix.com

Downloaded from - www.exammix.com

Visit - www.exammix.com & Download : All Shift CBT Question Papers (Hindi & English)

Q.79 **Four number-triads have been given, out of which three are alike in some manner and one is different. Select the number-triad that is different.**

Ans
✔ 1. (68, 48, 22)
✘ 2. (97, 63, 18)
✘ 3. (83, 24, 8)
✘ 4. (57, 35, 15)

Question ID : **63068026193**
Status : **Answered**
Chosen Option : **1**

Q.80

Ans
✔ 1.
✘ 2.
✘ 3.
✘ 4.

Question ID : **63068038076**
Status : **Answered**
Chosen Option : **1**

Q.81 **In the following figure, the hexagon represents liking for Risotto, the oval represents liking for Pasta and the rectangle represents liking for Pizza. Which set of letter/s represents those who like only Pasta and Risotto together?**

Ans
✘ 1. Only E
✔ 2. Only B
✘ 3. B, E and D
✘ 4. B and E

Question ID : **63068044874**
Status : **Answered**
Chosen Option : **2**

Q.82 **Which one set of letters/numbers when sequentially placed at the gaps in the given letter series shall complete it?**
a _ b _ _ c d d _ d e _ _ e _

Ans
✘ 1. abcdeef
✘ 2. abcdcee
✔ 3. bccdeee
✘ 4. bcbcdee

Question ID : **63068047032**
Status : **Answered**
Chosen Option : **3**

www.exammix.com

Downloaded from - www.exammix.com

Visit - www.exammix.com & Download : All Shift CBT Question Papers (Hindi & English)

Q.83 **Select the option that is related to the fourth number in the same way as the first number is related to the second number.**

25 : 7 :: ? : 9

Ans
✗ 1. 30
✗ 2. 29
✓ 3. 33
✗ 4. 40

Question ID : **63068026183**
Status : **Answered**
Chosen Option : **3**

Q.84 **Find the missing pair of letters from the list of alternatives.**

_ _od_ _rk

Ans
✗ 1. go
✓ 2. wo
✗ 3. mo
✗ 4. ho

Question ID : **63068038879**
Status : **Answered**
Chosen Option : **2**

Q.85 **In a certain code language, 'PLANE' is written as '73155'. How will 'FLAT' be written in that code language?**

Ans
✗ 1. 6311
✗ 2. 6213
✓ 3. 6312
✗ 4. 6321

Question ID : **63068047077**
Status : **Answered**
Chosen Option : **3**

Q.86

Ans
✗ 1.
✗ 2.
✗ 3.
✓ 4.

Question ID : **63068038604**
Status : **Answered**
Chosen Option : **3**

www.exammix.com

Downloaded from - www.exammix.com

Visit - www.exammix.com & Download : All Shift CBT Question Papers (Hindi & English)

Q.87

Ans
✔ 1.
✘ 2.
✘ 3.
✘ 4.

Question ID : **63068038780**
Status : **Answered**
Chosen Option : **1**

Q.88 Which pair does not belong with others?

Ans
✘ 1. 36:96
✔ 2. 21:24
✘ 3. 39:104
✘ 4. 15 : 40

Question ID : **63068038723**
Status : **Answered**
Chosen Option : **2**

Q.89 If TEN = 9 and LOGIC = 25, then MOBILE = ?

Ans
✔ 1. 36
✘ 2. 64
✘ 3. 49
✘ 4. 16

Question ID : **63068038651**
Status : **Answered**
Chosen Option : **1**

Q.90 In the following question, select the odd word from the given alternatives.

Ans
✔ 1. Service box
✘ 2. Golden duck
✘ 3. Leg bye
✘ 4. Bye

Question ID : **63068045040**
Status : **Answered**
Chosen Option : **1**

Q.91 Complete the following analogy.
3 : 24 :: 5 : ____

Ans
✔ 1. 120
✘ 2. 100
✘ 3. 130
✘ 4. 110

Question ID : **63068038914**
Status : **Answered**
Chosen Option : **4**

www.exammix.com

Downloaded from - www.exammix.com

Visit - www.exammix.com & Download : All Shift CBT Question Papers (Hindi & English)

Q.92

Ans
✔ 1.
✘ 2.
✘ 3.
✘ 4.

Question ID : **63068038009**
Status : **Answered**
Chosen Option : **1**

Q.93

Ans
✘ 1.
✘ 2.
✘ 3.
✔ 4.

Question ID : **63068038577**
Status : **Answered**
Chosen Option : **4**

Q.94 Which one set of letters when sequentially placed in the gaps in the given letter series shall complete it?
f n _ s f _ t _ _ n _ s

Ans
✘ 1. nsntf
✘ 2. fsnts
✘ 3. fnsft
✔ 4. tnsft

Question ID : **63068047027**
Status : **Answered**
Chosen Option : **4**

Q.95

Ans
✔ 1.
✘ 2.
✘ 3.
✘ 4.

Question ID : **63068038610**
Status : **Answered**
Chosen Option : **1**

www.exammix.com

Downloaded from - www.exammix.com

Visit - www.exammix.com & Download : All Shift CBT Question Papers (Hindi & English)

Q.96

Ans
✗ 1.
✗ 2.
✗ 3.
✓ 4.

Question ID : **63068044931**
Status : **Answered**
Chosen Option : **4**

Q.97 At Banjara hills, there are 6 buildings U, V, W, X, Y and Z having different heights. Building V is taller than building Y, which is not taller than building W. building X is shorter than building U but taller than building Z. Building Y is taller than building X but building V is not the tallest. W is shorter than only 2 buildings. Which building is second tallest?

Ans
✓ 1. V
✗ 2. W
✗ 3. U
✗ 4. Y

Question ID : **63068045140**
Status : **Answered**
Chosen Option : **1**

Q.98 Rinky knows that Pooja's marks are more than 2 but less than 7 in an exam. Palak knows that pooja's marks are more than 5 but less than 9. If both of them are correct, which of the following statements about Pooja's marks are definitely true?

Ans
✗ 1. It can have one of two possible values
✓ 2. It has only one value
✗ 3. It can have one of three possible values
✗ 4. No value is possible for it.

Question ID : **63068045111**
Status : **Answered**
Chosen Option : **2**

Q.99 In a row of 60 people, Ramesh is 18th from the left and Suresh is 13th from the right. Counting from the left end, what will be the position of Mahesh who is sitting exactly in the middle of Ramesh and Suresh?

Ans
✓ 1. 33
✗ 2. 32
✗ 3. 31
✗ 4. 34

Question ID : **63068047106**
Status : **Answered**
Chosen Option : **3**

www.exammix.com

Downloaded from - www.exammix.com

Visit - www.exammix.com & Download : All Shift CBT Question Papers (Hindi & English)

Q.100

Ans
✔ 1.
✘ 2.
✘ 3.
✘ 4.

Question ID : **63068038073**
Status : **Answered**
Chosen Option : **1**

Q.101 Identify the segment in the sentence which contains a grammatical error.

This box / is too heavy / to be lift / by one person.

Ans
✘ 1. by one person.
✘ 2. This box
✘ 3. is too heavy
✔ 4. to be lift

Question ID : **63068025765**
Status : **Answered**
Chosen Option : **4**

Q.102 Select the one-word substitute for the underlined group of words in the given sentence.

A lot of psychological studies these days are focused on <u>an emotional disorder characterized by an obsessive desire to lose weight by refusing to eat</u>.Youngsters fall prey to such unhealthy practices and lead an abnormal lifestyle. Media is a major contributor in creating such impractical ideas in the minds of people.

Ans
✔ 1. Anorexia
✘ 2. Schizophrenia
✘ 3. Claustrophobia
✘ 4. Autophobia

Question ID : **63068035093**
Status : **Answered**
Chosen Option : **2**

Q.103 The parts of a sentence have been jumbled and labelled as P, Q, R, S. Rearrange the jumbled parts to form a meaningful sentence.

many reasons (P) / there are (Q) /public transport to private transport (R) / why people prefer (S)

Ans
✔ 1. Q, P, S, R
✘ 2. P, S, R, Q
✘ 3. R, S, Q, P
✘ 4. Q, S, P, R

Question ID : **63068026010**
Status : **Answered**
Chosen Option : **1**

Downloaded from - www.exammix.com

Visit - www.exammix.com & Download : All Shift CBT Question Papers (Hindi & English)

Q.104 Choose the misspelt word

Ans
✔ 1. Utiliterian
✘ 2. Statistician
✘ 3. Electrician
✘ 4. Mathematician

Question ID : **63068036281**
Status : **Answered**
Chosen Option : **4**

Q.105

Ans
✘ 1.
✔ 2.
✘ 3.
✘ 4.

Question ID : **63068047498**
Status : **Answered**
Chosen Option : **2**

www.exammix.com

Downloaded from - www.exammix.com

Visit - www.exammix.com & Download : All Shift CBT Question Papers (Hindi & English)

Comprehension:

Read the passage carefully and choose the appropriate option of the given questions.

Happy is the man who acquires the habit of reading when he is young. He has secured a life-long source of pleasure, instruction and inspiration. As long as he has his beloved books, he need never feel lonely. He always has a pleasant occupation of leisure moments, so that he need never feel bored. He is the possessor of wealth more precious than gold. Ruskin Bond , the famous writer, calls books "Kings' Treasures" - treasuries filled, not with gold and silver and precious stones, but with riches much more valuable than these - knowledge, noble thoughts and high ideals. Poor indeed is the man who does not read and empty is his life. The blessings which the reading habit confers on its possessors are many, provided we choose the right kind of books. We can choose the books according to our taste. There are many noble books on history, biography, philosophy, religion, travel and science which we ought to read, and which will give us pleasure as well as education.

Books are the most faithful friends. Our friends may change, or die; but our books are always patiently waiting to talk to us. They are the most lasting product of human effort. Temples crumble into ruin, pictures and statues decay and over the period of time, books are destroyed by termites but the thoughts are survived for infinite generations. These thoughts speak to us through the printed page. Time does not destroy the great thoughts which are as fresh today as when they first passed through their author's mind. With the changing demands of time, some products are obsoleted and are replaced by more productive ones which are forgotten by the public after sometime. But the books whether popular or not, live forever in the minds. Literature preserves the cultural, social and political history of any nation. All these aspects were written in the form of prose, poetry etc. People read them not only for entertainment but also for motivation and inspiration to make their life smooth. Books always helped man in various spheres of life irrespective of any return. No wonder that the world keeps its books with utmost care and a reader becomes a 'book-lover'.

SubQuestion No : 106

Q.106 Ruskin Bond calls books 'King's Treasures' because

Ans

✔ 1. books contain priceless noble thoughts, ideals and knowledge

✘ 2. books can only be purchased by kings

✘ 3. books can only be read by kings.

✘ 4. books contain precious stones, gold etc.

Question ID : **63068035294**
Status : **Answered**
Chosen Option : **1**

www.exammix.com

Downloaded from - www.exammix.com

Visit - www.exammix.com & Download : All Shift CBT Question Papers (Hindi & English)

Comprehension:

Read the passage carefully and choose the appropriate option of the given questions.

Happy is the man who acquires the habit of reading when he is young. He has secured a life-long source of pleasure, instruction and inspiration. As long as he has his beloved books, he need never feel lonely. He always has a pleasant occupation of leisure moments, so that he need never feel bored. He is the possessor of wealth more precious than gold. Ruskin Bond , the famous writer, calls books "Kings' Treasures" - treasuries filled, not with gold and silver and precious stones, but with riches much more valuable than these - knowledge, noble thoughts and high ideals. Poor indeed is the man who does not read and empty is his life. The blessings which the reading habit confers on its possessors are many, provided we choose the right kind of books. We can choose the books according to our taste. There are many noble books on history, biography, philosophy, religion, travel and science which we ought to read, and which will give us pleasure as well as education.

Books are the most faithful friends. Our friends may change, or die; but our books are always patiently waiting to talk to us. They are the most lasting product of human effort. Temples crumble into ruin, pictures and statues decay and over the period of time, books are destroyed by termites but the thoughts are survived for infinite generations. These thoughts speak to us through the printed page. Time does not destroy the great thoughts which are as fresh today as when they first passed through their author's mind. With the changing demands of time, some products are obsoleted and are replaced by more productive ones which are forgotten by the public after sometime. But the books whether popular or not, live forever in the minds. Literature preserves the cultural, social and political history of any nation. All these aspects were written in the form of prose, poetry etc. People read them not only for entertainment but also for motivation and inspiration to make their life smooth. Books always helped man in various spheres of life irrespective of any return. No wonder that the world keeps its books with utmost care and a reader becomes a 'book-lover'.

SubQuestion No : 107

Q.107 Reading habit is a blessing in disguise as

Ans

✗ 1. it separates us from our near and dear ones

✗ 2. it is a tiring recreation

✗ 3. it is way to show off the belongings

✓ 4. it balances mental and physical peace of mind

Question ID : **63068035295**
Status : **Answered**
Chosen Option : **4**

www.exammix.com

Downloaded from - www.exammix.com

Visit - www.exammix.com & Download : All Shift CBT Question Papers (Hindi & English)

Comprehension:

Read the passage carefully and choose the appropriate option of the given questions.

Happy is the man who acquires the habit of reading when he is young. He has secured a life-long source of pleasure, instruction and inspiration. As long as he has his beloved books, he need never feel lonely. He always has a pleasant occupation of leisure moments, so that he need never feel bored. He is the possessor of wealth more precious than gold. Ruskin Bond , the famous writer, calls books "Kings' Treasures" - treasuries filled, not with gold and silver and precious stones, but with riches much more valuable than these - knowledge, noble thoughts and high ideals. Poor indeed is the man who does not read and empty is his life. The blessings which the reading habit confers on its possessors are many, provided we choose the right kind of books. We can choose the books according to our taste. There are many noble books on history, biography, philosophy, religion, travel and science which we ought to read, and which will give us pleasure as well as education.

Books are the most faithful friends. Our friends may change, or die; but our books are always patiently waiting to talk to us. They are the most lasting product of human effort. Temples crumble into ruin, pictures and statues decay and over the period of time, books are destroyed by termites but the thoughts are survived for infinite generations. These thoughts speak to us through the printed page. Time does not destroy the great thoughts which are as fresh today as when they first passed through their author's mind. With the changing demands of time, some products are obsoleted and are replaced by more productive ones which are forgotten by the public after sometime. But the books whether popular or not, live forever in the minds. Literature preserves the cultural, social and political history of any nation. All these aspects were written in the form of prose, poetry etc. People read them not only for entertainment but also for motivation and inspiration to make their life smooth. Books always helped man in various spheres of life irrespective of any return. No wonder that the world keeps its books with utmost care and a reader becomes a 'book-lover'.

SubQuestion No : 108

Q.108 Of the products of human efforts and of the friends, books are the most

Ans

✗ 1. permanent and peevish

✓ 2. permanent and faithful

✗ 3. enjoyable and disloyal

✗ 4. transient and faithful

Question ID : **63068035296**
Status : **Answered**
Chosen Option : **4**

www.exammix.com

Downloaded from - www.exammix.com

Visit - www.exammix.com & Download : All Shift CBT Question Papers (Hindi & English)

Comprehension:

Read the passage carefully and choose the appropriate option of the given questions.

Happy is the man who acquires the habit of reading when he is young. He has secured a life-long source of pleasure, instruction and inspiration. As long as he has his beloved books, he need never feel lonely. He always has a pleasant occupation of leisure moments, so that he need never feel bored. He is the possessor of wealth more precious than gold. Ruskin Bond , the famous writer, calls books "Kings' Treasures" - treasuries filled, not with gold and silver and precious stones, but with riches much more valuable than these - knowledge, noble thoughts and high ideals. Poor indeed is the man who does not read and empty is his life. The blessings which the reading habit confers on its possessors are many, provided we choose the right kind of books. We can choose the books according to our taste. There are many noble books on history, biography, philosophy, religion, travel and science which we ought to read, and which will give us pleasure as well as education.

Books are the most faithful friends. Our friends may change, or die; but our books are always patiently waiting to talk to us. They are the most lasting product of human effort. Temples crumble into ruin, pictures and statues decay and over the period of time, books are destroyed by termites but the thoughts are survived for infinite generations. These thoughts speak to us through the printed page. Time does not destroy the great thoughts which are as fresh today as when they first passed through their author's mind. With the changing demands of time, some products are obsoleted and are replaced by more productive ones which are forgotten by the public after sometime. But the books whether popular or not, live forever in the minds. Literature preserves the cultural, social and political history of any nation. All these aspects were written in the form of prose, poetry etc. People read them not only for entertainment but also for motivation and inspiration to make their life smooth. Books always helped man in various spheres of life irrespective of any return. No wonder that the world keeps its books with utmost care and a reader becomes a 'book-lover'.

SubQuestion No : 109

Q.109 According to the passage, what are not destroyed or decayed?

Ans

✔ 1. Thoughts

✘ 2. Books

✘ 3. Statues

✘ 4. Temples

Question ID : **63068035297**
Status : **Answered**
Chosen Option : **1**

www.exammix.com

Downloaded from - www.exammix.com

Visit - www.exammix.com & Download : All Shift CBT Question Papers (Hindi & English)

Comprehension:

Read the passage carefully and choose the appropriate option of the given questions.

Happy is the man who acquires the habit of reading when he is young. He has secured a life-long source of pleasure, instruction and inspiration. As long as he has his beloved books, he need never feel lonely. He always has a pleasant occupation of leisure moments, so that he need never feel bored. He is the possessor of wealth more precious than gold. Ruskin Bond , the famous writer, calls books "Kings' Treasures" - treasuries filled, not with gold and silver and precious stones, but with riches much more valuable than these - knowledge, noble thoughts and high ideals. Poor indeed is the man who does not read and empty is his life. The blessings which the reading habit confers on its possessors are many, provided we choose the right kind of books. We can choose the books according to our taste. There are many noble books on history, biography, philosophy, religion, travel and science which we ought to read, and which will give us pleasure as well as education.

Books are the most faithful friends. Our friends may change, or die; but our books are always patiently waiting to talk to us. They are the most lasting product of human effort. Temples crumble into ruin, pictures and statues decay and over the period of time, books are destroyed by termites but the thoughts are survived for infinite generations. These thoughts speak to us through the printed page. Time does not destroy the great thoughts which are as fresh today as when they first passed through their author's mind. With the changing demands of time, some products are obsoleted and are replaced by more productive ones which are forgotten by the public after sometime. But the books whether popular or not, live forever in the minds. Literature preserves the cultural, social and political history of any nation. All these aspects were written in the form of prose, poetry etc. People read them not only for entertainment but also for motivation and inspiration to make their life smooth. Books always helped man in various spheres of life irrespective of any return. No wonder that the world keeps its books with utmost care and a reader becomes a 'book-lover'.

SubQuestion No : 110

Q.110 The world keeps its books with care because

Ans
✔ 1. they help us in various spheres of life.
✘ 2. they bring innovative ideas.
✘ 3. they educate us
✘ 4. they make us wealthy.

Question ID : **63068035298**
Status : **Answered**
Chosen Option : **1**

Q.111

Ans
✘ 1.
✘ 2.
✔ 3.
✘ 4.

Question ID : **63068047507**
Status : **Answered**
Chosen Option : **3**

www.exammix.com

Downloaded from - www.exammix.com

Visit - www.exammix.com & Download : All Shift CBT Question Papers (Hindi & English)

Q.112

Ans
✔ 1.
✘ 2.
✘ 3.
✘ 4.

Question ID : **63068047531**
Status : **Answered**
Chosen Option : **1**

Q.113

Ans
✔ 1.
✘ 2.
✘ 3.
✘ 4.

Question ID : **63068047552**
Status : **Answered**
Chosen Option : **1**

Q.114

Ans
✔ 1.
✘ 2.
✘ 3.
✘ 4.

Question ID : **63068047519**
Status : **Answered**
Chosen Option : **1**

Q.115

Ans
✔ 1.
✘ 2.
✘ 3.
✘ 4.

Question ID : **63068047542**
Status : **Answered**
Chosen Option : **4**

www.exammix.com

Downloaded from - www.exammix.com

Visit - www.exammix.com & Download : All Shift CBT Question Papers (Hindi & English)

Comprehension:

SubQuestion No : 116

Q.116

Ans
✗ 1.
✓ 2.
✗ 3.
✗ 4.

Question ID : **63068047613**
Status : **Answered**
Chosen Option : **1**

Comprehension:

SubQuestion No : 117

Q.117

Ans
✗ 1.
✓ 2.
✗ 3.
✗ 4.

Question ID : **63068047614**
Status : **Answered**
Chosen Option : **1**

Comprehension:

SubQuestion No : 118

Q.118

Ans
✗ 1.
✓ 2.
✗ 3.
✗ 4.

Question ID : **63068047615**
Status : **Answered**
Chosen Option : **2**

Comprehension:

SubQuestion No : 119

Q.119

Ans
✓ 1.
✗ 2.
✗ 3.
✗ 4.

Question ID : **63068047616**
Status : **Answered**
Chosen Option : **3**

www.exammix.com

Downloaded from - www.exammix.com

Visit - www.exammix.com & Download : All Shift CBT Question Papers (Hindi & English)

Comprehension:

SubQuestion No : 120

Q.120

Ans
✗ 1.
✗ 2.
✓ 3.
✗ 4.

Question ID : **63068047617**
Status : **Answered**
Chosen Option : **3**

Q.121 In MS Word 2019, which shortcut key is used to paste the copied text?

Ans
✗ 1. Shift + Ctrl
✗ 2. Shift + Alt
✗ 3. Alt + Insert
✓ 4. Shift + Insert

Question ID : **63068047216**
Status : **Answered**
Chosen Option : **1**

Q.122 Which electronic devices were used for manufacturing computers of different generations?
I. A vaccum tube
II. A transistor
III. An IC chip

Ans
✗ 1. I and III
✓ 2. I, II and III
✗ 3. I and II
✗ 4. II and III

Question ID : **63068047120**
Status : **Answered**
Chosen Option : **4**

Q.123 Which of the following is/are type(s) of search in search engines?
I. Fields
II. Ranking

Ans
✗ 1. Only II
✗ 2. Only I
✗ 3. Neither I nor II
✓ 4. Both I and II

Question ID : **63068047328**
Status : **Answered**
Chosen Option : **2**

www.exammix.com

Downloaded from - www.exammix.com

Visit - www.exammix.com & Download : All Shift CBT Question Papers (Hindi & English)

Q.124 Meta Tags provide _____ for search engine robots.
I. direction
II. Information

Ans
✗ 1. Neither I nor II
✓ 2. Both I and II
✗ 3. Only I
✗ 4. Only II

Question ID : **63068047320**
Status : **Answered**
Chosen Option : **2**

Q.125 Which of the following is a/are search engine?
I. Looksmart
II. Alta Vista

Ans
✓ 1. Both I and II
✗ 2. Only I
✗ 3. Only II
✗ 4. Neither I nor II

Question ID : **63068047314**
Status : **Answered**
Chosen Option : **3**

Q.126 In MS PowerPoint 2019, which shortcut key is used to show or hide the guides?

Ans
✗ 1. Alt + F11
✓ 2. Alt + F9
✗ 3. Alt + F10
✗ 4. Alt + F12

Question ID : **63068047246**
Status : **Answered**
Chosen Option : **1**

Q.127 Several new types of exciting applications like _____ emerged during the fifth generation period.
I. electronic commerce
II. Virtual libraries
III. Virtual classrooms

Ans
✗ 1. I and II
✗ 2. I and III
✗ 3. II and III
✓ 4. I, II and III

Question ID : **63068047131**
Status : **Answered**
Chosen Option : **4**

www.exammix.com

Downloaded from - www.exammix.com

Visit - www.exammix.com & Download : All Shift CBT Question Papers (Hindi & English)

Q.128 Consider the following directory entry as shown in figure.
Which pair is/are correct about given directory entry?
I. lock - used when a process desires exclusive access to a file
II. flag - used to differentiate between different kinds of directory entries

Ans
✗ 1. Only II
✓ 2. Both I and II
✗ 3. Neither I nor II
✗ 4. Only I

Question ID : **63068047279**
Status : **Answered**
Chosen Option : **2**

Q.129 In MS Excel 2019, which shortcut key is used to open new workbook?

Ans
✗ 1. Alt + N
✓ 2. Ctrl + N
✗ 3. Alt + W
✗ 4. Ctrl + W

Question ID : **63068047227**
Status : **Answered**
Chosen Option : **1**

Q.130 'Live Journal' publishing site was launched in which year?

Ans
✗ 1. 1997
✗ 2. 1995
✗ 3. 2001
✓ 4. 1999

Question ID : **63068047351**
Status : **Answered**
Chosen Option : **4**

Q.131

Ans
✗ 1.
✓ 2.
✗ 3.
✗ 4.

Question ID : **63068047163**
Status : **Answered**
Chosen Option : **2**

www.exammix.com

Downloaded from - www.exammix.com

Visit - www.exammix.com & Download : All Shift CBT Question Papers (Hindi & English)

Q.132 In search engines, which of the following is a/are part(s) of user interface?
I. Search Interface
II. Result interface

Ans
✔ 1. Both I and II
✘ 2. Only II
✘ 3. Only I
✘ 4. Neither I nor II

Question ID : **63068047339**
Status : **Answered**
Chosen Option : **3**

Q.133

Ans
✔ 1.
✘ 2.
✘ 3.
✘ 4.

Question ID : **63068047409**
Status : **Answered**
Chosen Option : **4**

Q.134 Which input device is used for digitizing pictures, maps and drawing?

Ans
✔ 1. Digitizer
✘ 2. OCR
✘ 3. OMR
✘ 4. MICR

Question ID : **63068047154**
Status : **Answered**
Chosen Option : **1**

Q.135 Which of the following is not a valid search result while searching 'Sound*' on a search engine?

Ans
✘ 1. Soundness
✘ 2. Sound case
✘ 3. Sound effect
✔ 4. Surround sound

Question ID : **63068047317**
Status : **Answered**
Chosen Option : **3**

www.exammix.com

Downloaded from - www.exammix.com

Visit - www.exammix.com & Download : All Shift CBT Question Papers (Hindi & English)

Q.136 In MS Excel 2019, which shortcut key is used to underline the text?
I. Ctrl + U
II. Ctrl + 4

Ans
✗ 1. Neither I nor II
✗ 2. Only I
✓ 3. Both I and II
✗ 4. Only II

Question ID : **63068047225**
Status : **Answered**
Chosen Option : **3**

Q.137 If you would like to keep your photos private in facebook, then arrange the following steps in correct order from first to last.
I. Privacy
II. Profile
III. Basic
IV. Edit Photo Albums Privacy Settings

Ans
✗ 1. I, III, II and IV
✗ 2. I, II, IV and III
✓ 3. I, II, III and IV
✗ 4. II, III, I and IV

Question ID : **63068047363**
Status : **Answered**
Chosen Option : **4**

Q.138 Bar code uses _____ scanning technology.

Ans
✗ 1. Heat
✗ 2. light beam
✓ 3. laser beam
✗ 4. magnetic ink

Question ID : **63068047149**
Status : **Answered**
Chosen Option : **4**

Q.139 Which of following are the video sharing sites?
I. Youtube
II. Vimeo

Ans
✗ 1. Neither I nor II
✗ 2. Only I
✓ 3. Both I and II
✗ 4. Only II

Question ID : **63068047402**
Status : **Answered**
Chosen Option : **2**

www.exammix.com

Downloaded from - www.exammix.com

Visit - www.exammix.com & Download : All Shift CBT Question Papers (Hindi & English)

Q.140 In which year was the version 1.0 of MS DOS launched?

Ans
1. 1984
2. 1983
3. 1981
4. 1978

Question ID : **63068047266**
Status : **Answered**
Chosen Option : **3**

Q.141 In MS PowerPoint 2019, which shortcut key is used to repeat the last find action?

Ans
1. Shift + F3
2. Shift + F4
3. Shift + F2
4. Shift + F5

Question ID : **63068047250**
Status : **Answered**
Chosen Option : **1**

Q.142 Which one of these is a softcopy output device?
I. Printer
II. Monitor

Ans
1. Only II
2. Both I and II
3. Only I
4. Neither I nor II

Question ID : **63068047168**
Status : **Answered**
Chosen Option : **3**

Q.143 What is the full form of SMS?

Ans
1. Short Message Sender
2. Small Message Sender
3. Short Message Service
4. Small Message Service

Question ID : **63068047378**
Status : **Answered**
Chosen Option : **3**

www.exammix.com

Downloaded from - www.exammix.com

Visit - www.exammix.com & Download : All Shift CBT Question Papers (Hindi & English)

Q.144 Which of the following statement is NOT correct?
I. Programmers wrote instructions in machine and assembly languages during first generation.
II. Batch operating system emerged during second generation.

Ans
✗ 1. Only II
✓ 2. Neither I nor II
✗ 3. Both I and II
✗ 4. Only I

Question ID : **63068044471**
Status : **Answered**
Chosen Option : **3**

Q.145 Which of the following is a/are capability offered by network operating systems?
I. Allowing users to access to various resources of the network costs.
II. Remote and local resources appear identical.

Ans
✓ 1. Both I and II
✗ 2. Only II
✗ 3. Neither I nor II
✗ 4. Only I

Question ID : **63068047275**
Status : **Answered**
Chosen Option : **4**

Q.146 In MS Word 2019, which of the following pair of tab – function is correct?
I. Insert – Watermark
II. Review – Shapes

Ans
✗ 1. Only I
✗ 2. Only II
✗ 3. Both I and II
✓ 4. Neither I nor II

Question ID : **63068047213**
Status : **Answered**
Chosen Option : **3**

Q.147 Which of the following is/ are limitation(s) of magnetic tapes?
I. There is no effect of dust on it.
II. Twisting of tape ribbon results in no data loss.

Ans
✓ 1. Neither I nor II
✗ 2. Both I and II
✗ 3. Only II
✗ 4. Only I

Question ID : **63068047192**
Status : **Answered**
Chosen Option : **4**

www.exammix.com

Downloaded from - www.exammix.com

Visit - www.exammix.com & Download : All Shift CBT Question Papers (Hindi & English)

Q.148 Physical components that make up your computer are known as:

Ans
1. Software
2. Web browser
3. Hardware
4. Utilities

Question ID : **63068047649**
Status : **Answered**
Chosen Option : **4**

Q.149 Which of the following statements is/are not correct?
I. Full form of PUK code is Personal Unblocking Key code.
II. PUK code consists of 8 digits.

Ans
1. Both I and II
2. Neither I nor II
3. Only I
4. Only II

Question ID : **63068047394**
Status : **Answered**
Chosen Option : **4**

Q.150 Which of the following are the aspects of your Facebook Account?
I. Wall and Status
II. Like/Comment
III. Photos

Ans
1. Only II
2. I and II
3. II and III
4. I, II and III

Question ID : **63068047362**
Status : **Answered**
Chosen Option : **4**

www.exammix.com

Downloaded from - www.exammix.com